Last Name:

First Name:

UTEID:

SCORE:

Deadline for CH 318 POW 9: Nov 2, 2009 3:00 PM

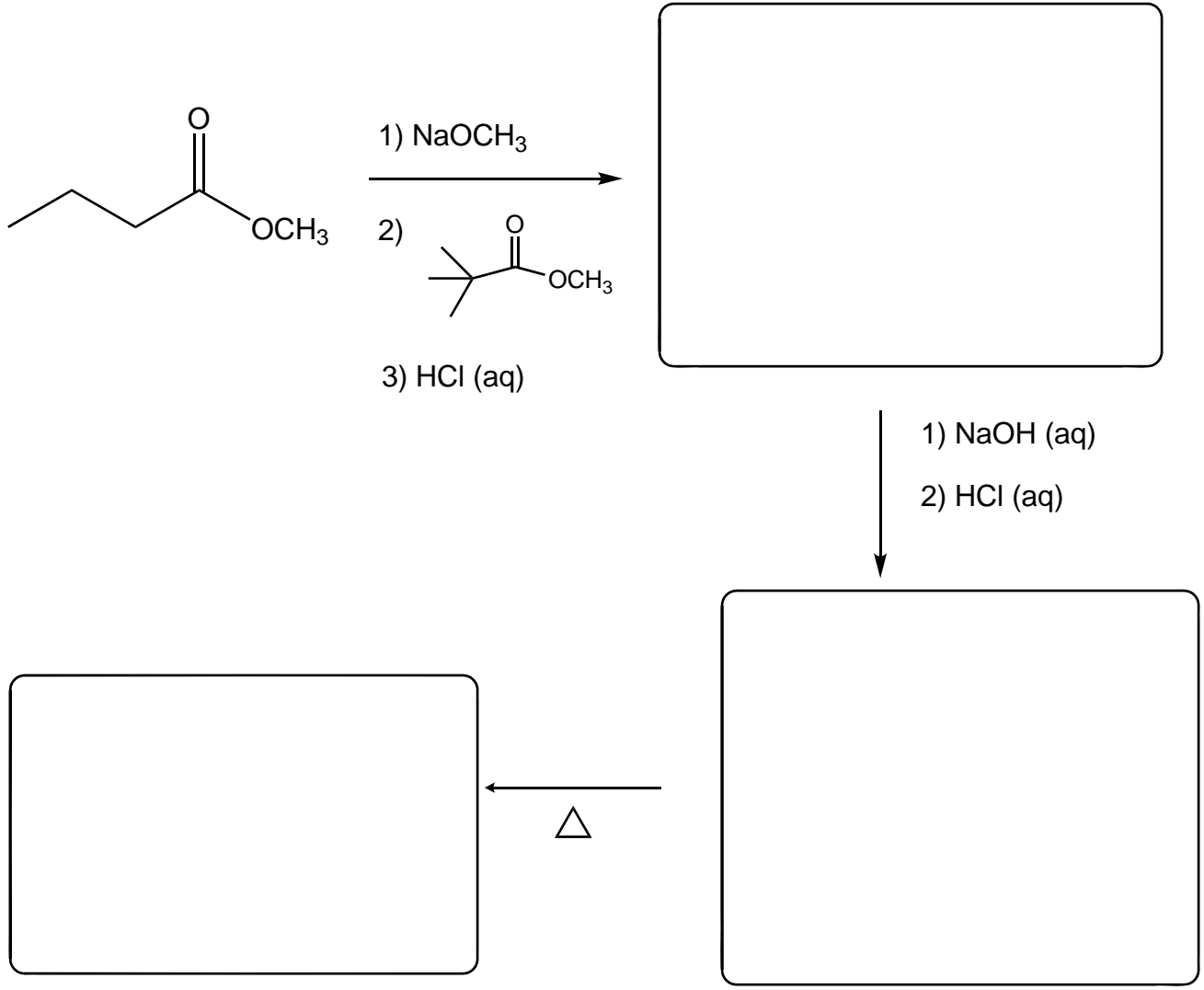

Multi-step synthesis: Provide products for the following sequence of reactions. Draw each product in the box provided.

Reactions: Draw the products for the following transformations. No stereochemistry is required.

A)

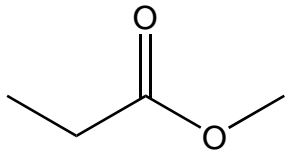

1) NaOMe

2) PhCHO
3) H_3O^+

B)

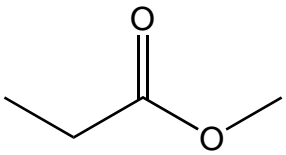

2

(It reacts with itself)

1) NaOMe

2) H_3O^+

C)

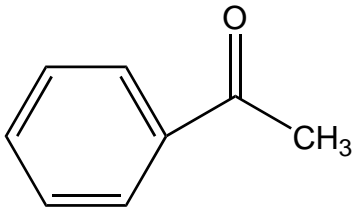

1) NaOH

2) PhCHO

D)

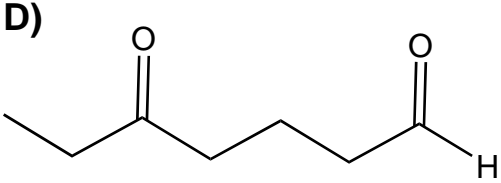

NaOH (aq)

heat